


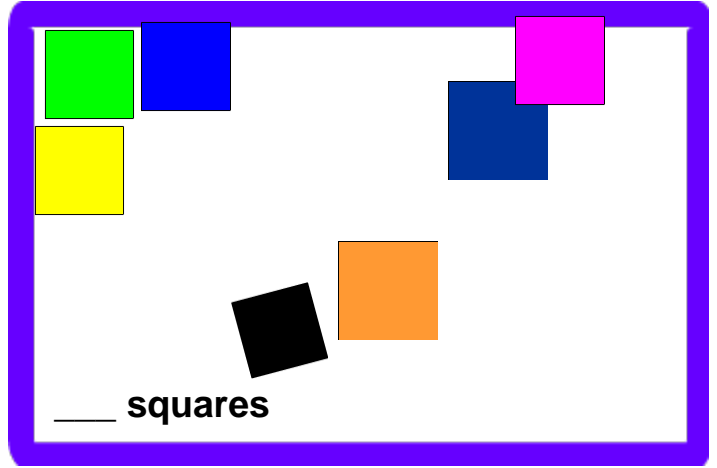


Name _____ Date _____

How many?



_____ sheep




_____ squares




_____ kittens



_____ stars



_____ Teddy-bear



_____ monkeys



Answers

5 sheep

7 squares

6 kittens

4 stars

1 Teddy-bear

3 monkeys